Year 6

Four Operations

A

Name _____

1 Calculate.

2,140 + 794 = _____

10,000 − 4,192 = _____

3,261 × 7 = _____

276 ÷ 4 = _____

4 marks

2 Complete the missing digits.

	2	☐	7	4
+	☐	1	4	☐
	5	5	1	7

2 marks

3 Eva's House is worth £653, 000
Amir's house is worth £179, 000 less than Eva's house.

Complete the bar model to represent the information..

Eva's house _____

Amir's house _____ ⟷ _____

2 marks

4

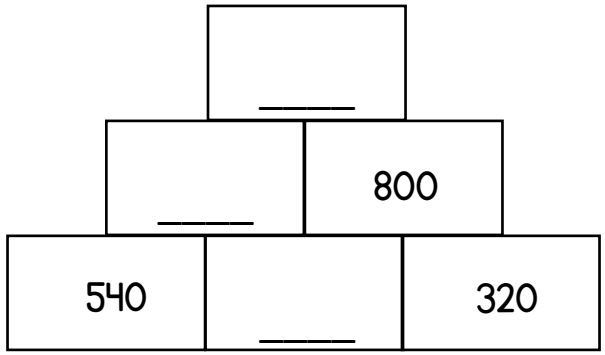

Complete the addition pyramid.

3 marks

5 Amy completes the calculation 145 ÷ 6
She gets a remainder of 7
Explain how you know Amy is incorrect.

1 mark

6 Pencils are put into packs of 24
There are 3,608 pencils.
How many packs of pencils can be made?

_____ full packs _____ pencils left over.

1 mark

How many more pencils are needed to make another full pack?

_____

1 mark

7 Complete the missing numbers.

$$8 \times 6 = 4 \times \square$$

1 mark

$$\square \div 6 = 444 \div 12$$

1 mark

8 4 boxes weigh 292 kg.
4 boxes and 7 bags weigh 656 kg.
How much does one bag weigh?

_____ kg

2 marks

9 There are 5 times as many pens in box A than box B.
Tom moves 76 pens from box A to box B.
Both boxes now have the same number of pens.
How many pens are in box A now?

_____ pens

2 marks

Circle how confident you feel with four operations.

1	2	3	4	5
Not confident				Very confident