Year 6

Four Operations

A

Name _____

1 Calculate.

2,140 + 794 = 2,934

10,000 − 4,192 = 5,808

3,261 × 7 = 22,827

276 ÷ 4 = 69

4 marks

2 Complete the missing digits.

	2	3	7	4
+	3	1	4	3
	5	5	1	7

2 marks

3

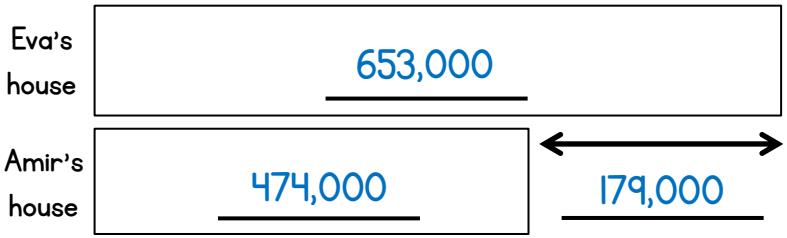

Eva's House is worth £653, 000
Amir's house is worth £179, 000 less than Eva's house.

Complete the bar model to represent the information..

2 marks

4

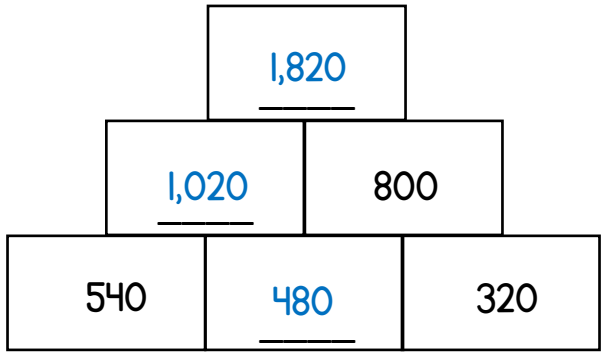

Complete the addition pyramid.

3 marks

5 Amy completes the calculation 145 ÷ 6
She gets a remainder of 7
Explain how you know Amy is incorrect.

If the divisor is 6 then the remainder cannot be greater than 5

1 mark

6 Pencils are put into packs of 24
There are 3,608 pencils.
How many packs of pencils can be made?

150 full packs 8 pencils left over.

1 mark

How many more pencils are needed to make another full pack?

16

1 mark

7 Complete the missing numbers.

$8 \times 6 = 4 \times \boxed{12}$

$\boxed{222} \div 6 = 444 \div 12$

1 mark

1 mark

8 4 boxes weigh 292 kg.
4 boxes and 7 bags weigh 656 kg.
How much does one bag weigh?

52 kg

2 marks

9 There are 5 times as many pens in box A than box B.
Tom moves 76 pens from box A to box B.
Both boxes now have the same amount of pens.
How many pens are in box A now?

114 pens

2 marks

Circle how confident you feel with four operations.

1	2	3	4	5
Not confident				Very confident