Everyone should <u>complete the first page</u>. If you find this straightforward then challenge yourself with one or more of the tasks that follow this first page. There is also a Chilli Challenge at the very end! Have fun!

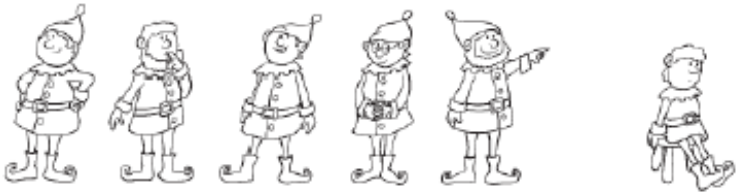

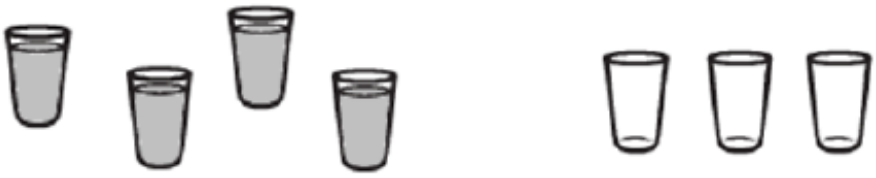

5 + 1 = ☐ 1 + 5 = ☐

6 − 5 = ☐ 6 − 1 = ☐

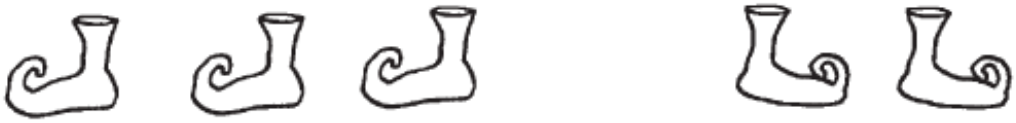

4 + 3 = ☐ 3 + 4 = ☐

7 − 4 = ☐ 7 − 3 = ☐

3 + 2 = ☐ 2 + 3 = ☐

5 − 2 = ☐ 5 − 3 = ☐

**<u>Complete the Fact Family Triangles</u> for each of the Fact Families on the previous page. I have completed the first one for you as an example.**

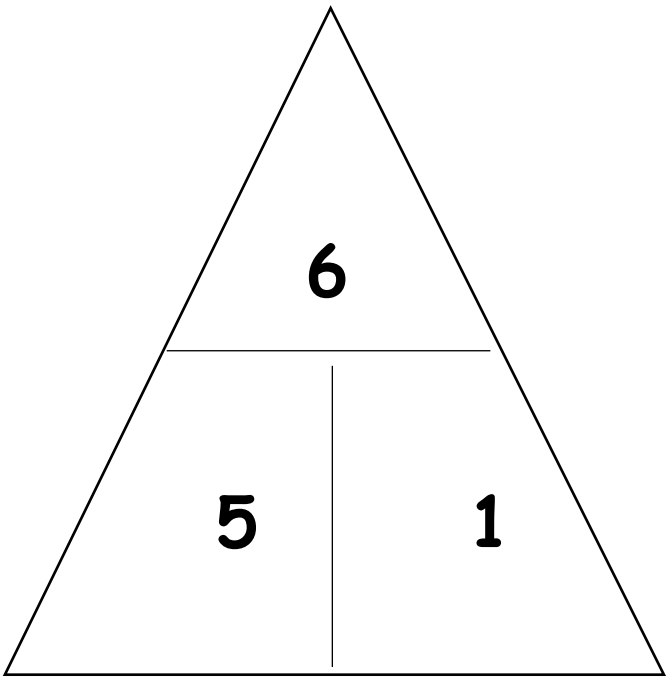


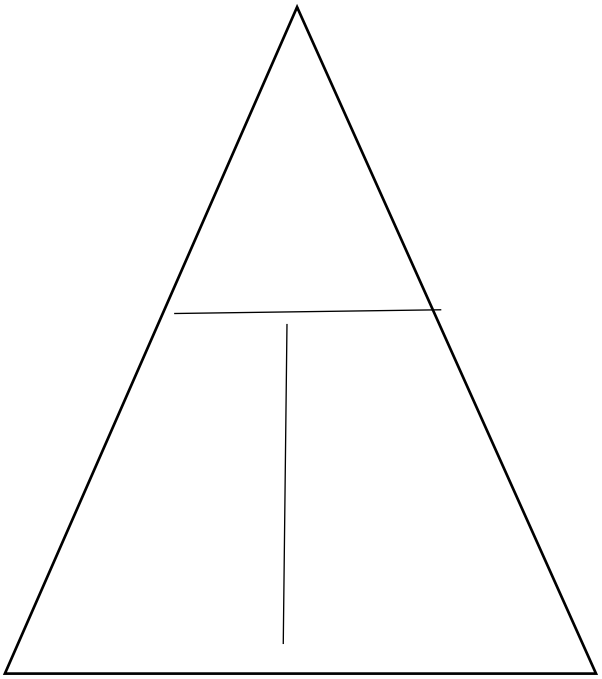

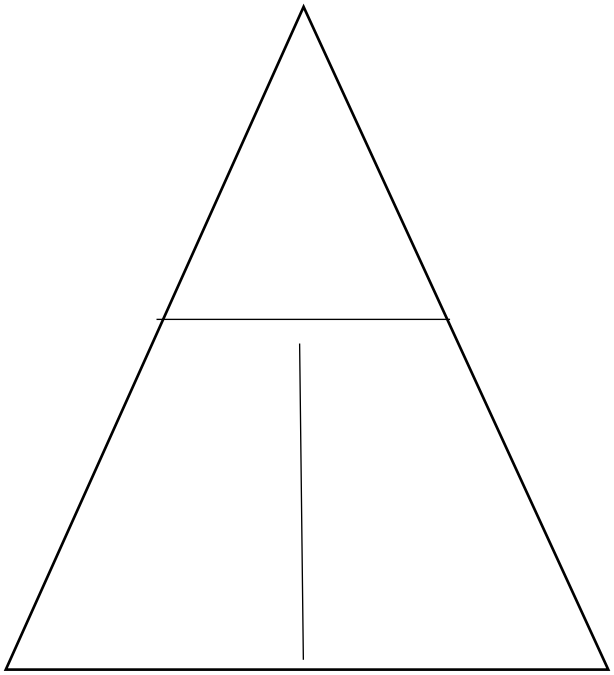

**Complete the Equations and Fact Family Triangle for the image below.**

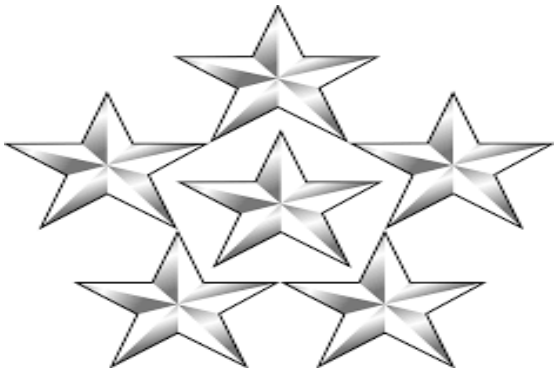

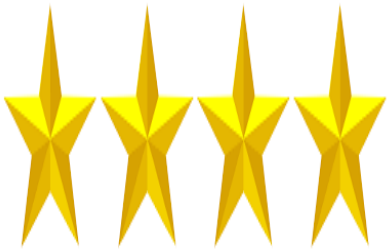

6 + 4 = 10

4 + 6 = ☐

10 – 6 = ☐

10 - ☐ = ☐

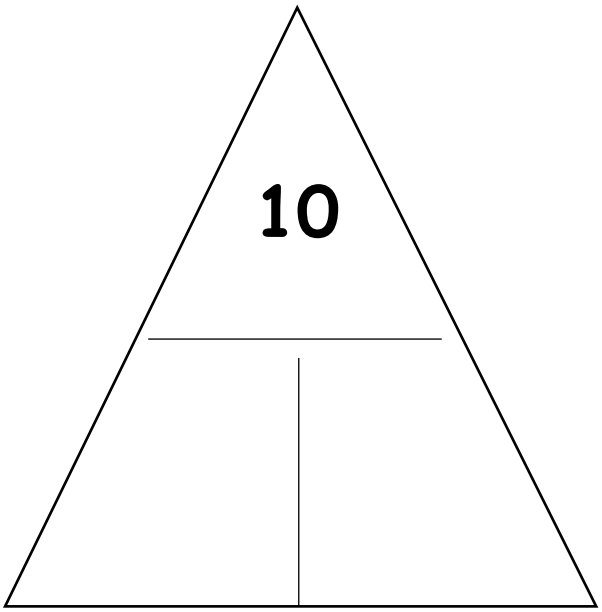

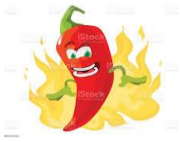

**Draw and write out your own images, equations and Fact Family Triangle.**