Cut out the cards and give one set per group.

Add 1 more.	**+ 1**
Add 2 more.	**+ 2**
Add 3 more.	**+ 3**
Add 4 more.	**+ 4**

Copyright © Mathematics Mastery 2015

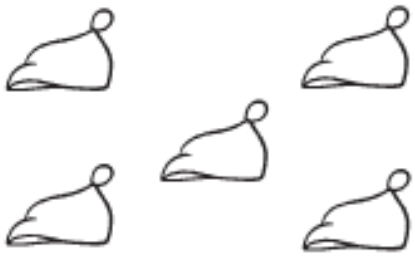

Cut out the cards and give one set per group.

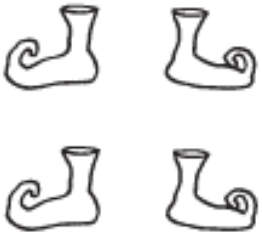

Draw **2 more** hats.

5 + 2 = ☐

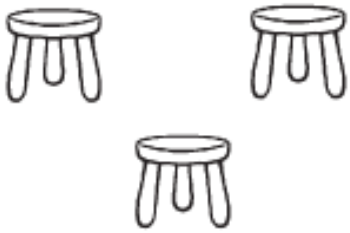

Draw **3 more** shoes.

4 + 3 = ☐

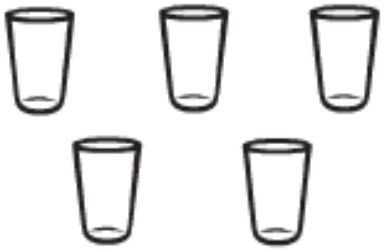

Draw **1 more** stool.

3 + 1 = ☐

Draw **4 more** glasses.

5 + 4 = ☐

Copyright © Mathematics Mastery 2015

Draw and complete the equations.

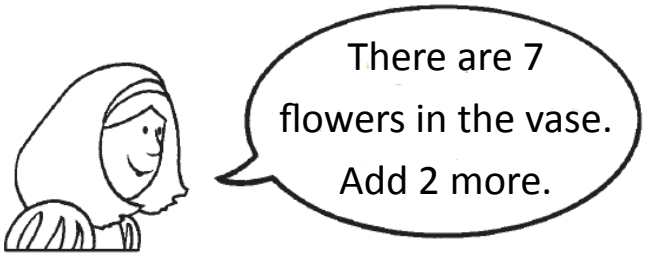

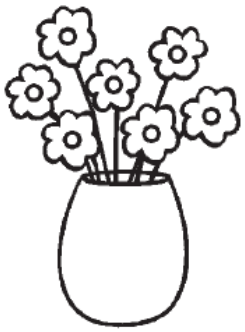

7 + 2 = ☐

There will be ☐ flowers in the vase.

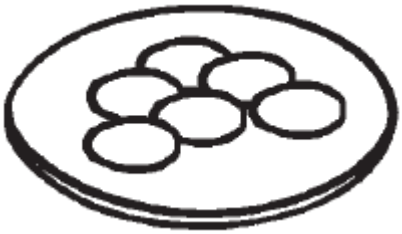

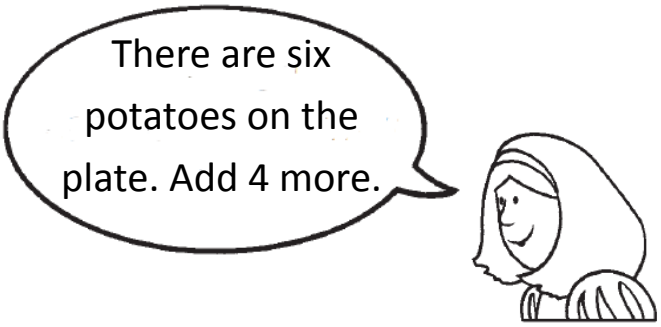

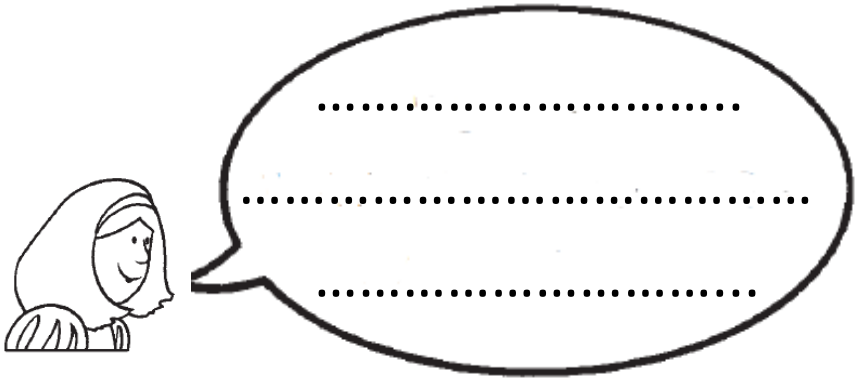

6 + 4 = ☐

There will be ☐ potatoes on the plate.

☐ + ☐ = ☐

.....

Copyright © Mathematics Mastery 2015